Converting Time Between Digital and Analogue Clocks

1. Convert the following times on these analogue clocks to digital time.

a)

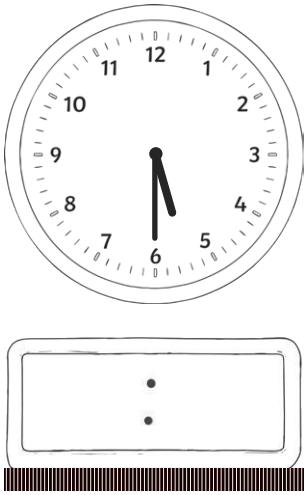

b)

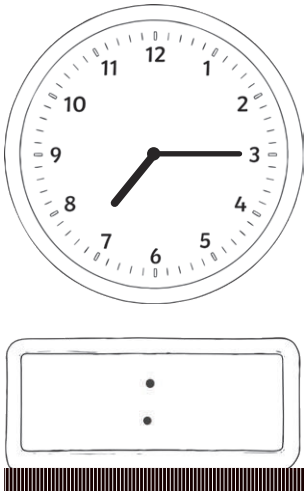

c)

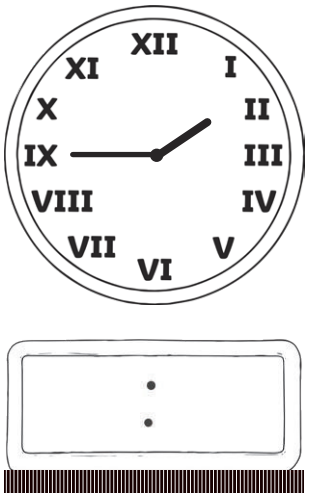

d)

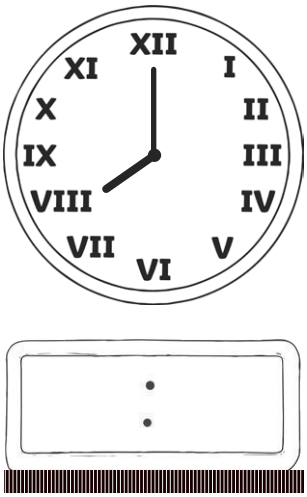

e)

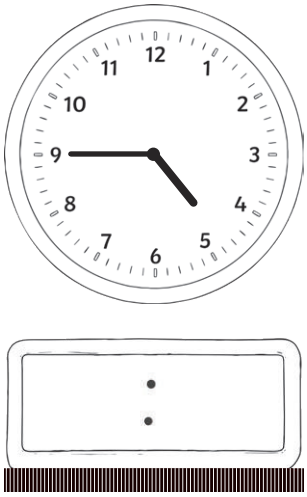

f)

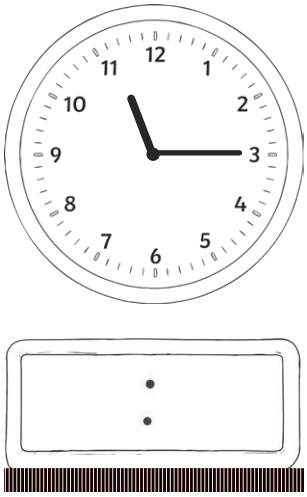

2. Draw the following times on these clock faces.

a)

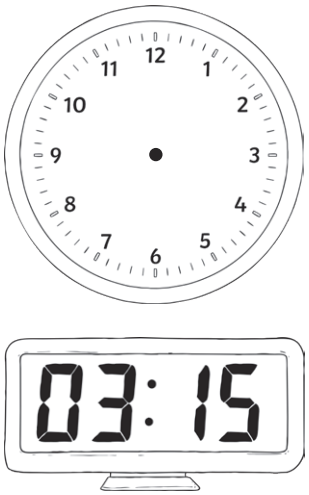

b)

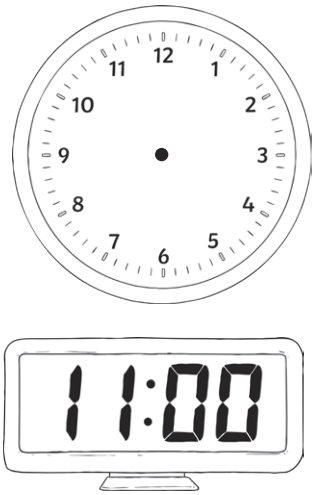

c)

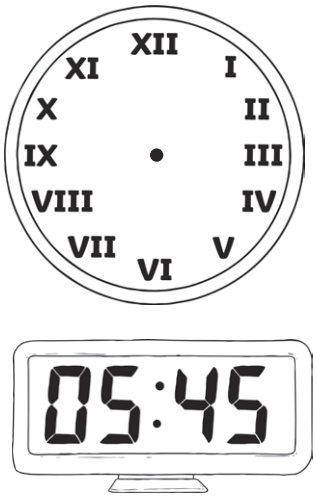

d)

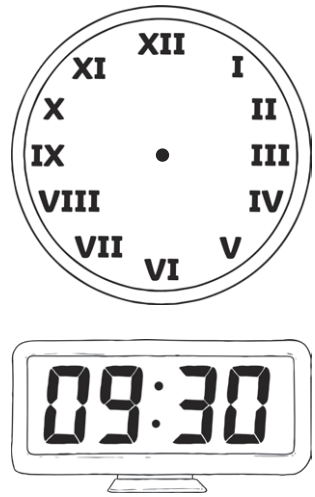

e)

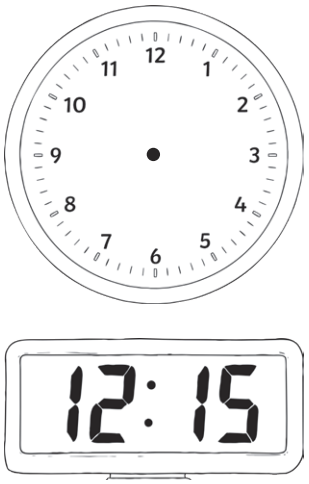

f)

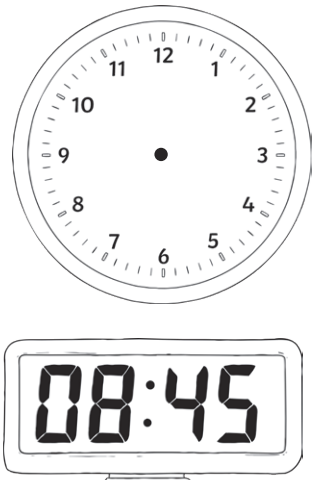

Converting Time Between Digital and Analogue Clocks **Answers**

1.

a) **05:30** also accept **17:30**

b) **07:15** also accept **19:15**

c) **01:45** also accept **13:45**

d) **08:00** also accept **20:00**

e) **04:45** also accept **16:45**

f) **11:15** also accept **23:15**

2.

a) 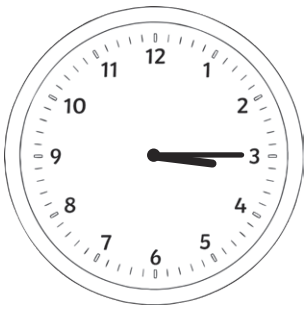

b) 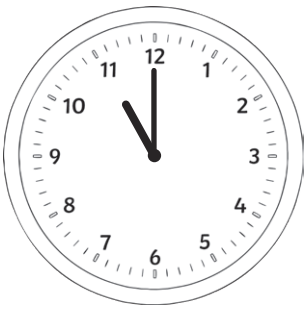

c) 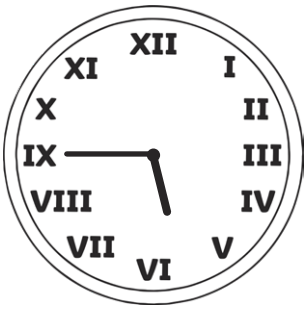

d) 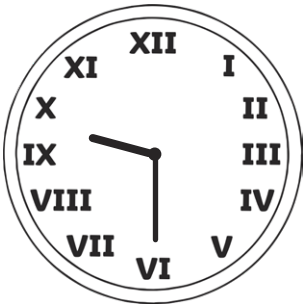

e) 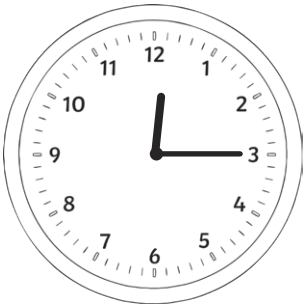

f) 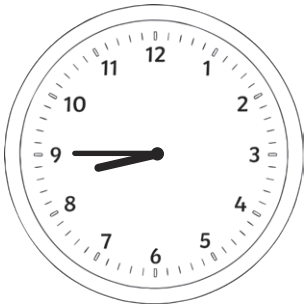

Converting Time Between Digital and Analogue Clocks

1. Convert the following times on these analogue clocks to digital time.

a)

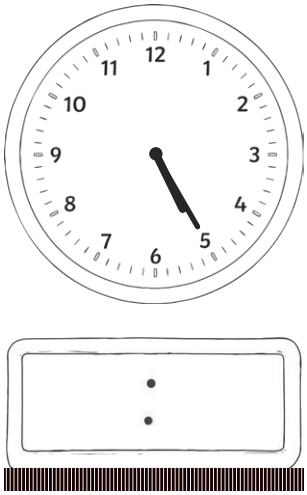

b)

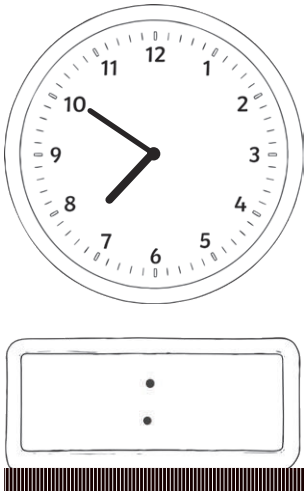

c)

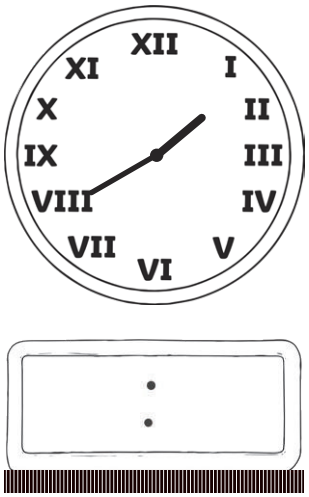

d)

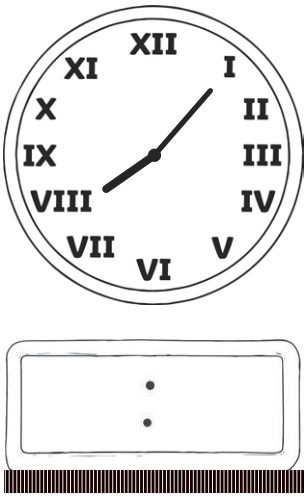

e)

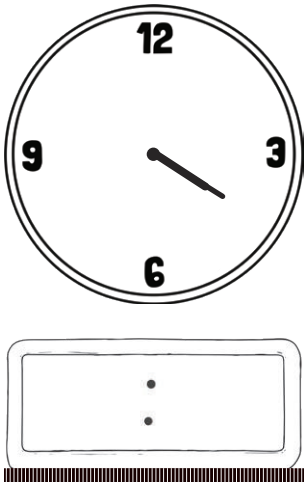

f)

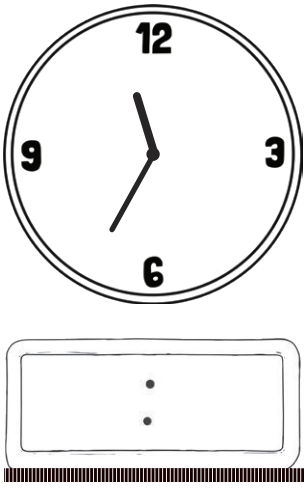

2. Draw the following times on these clock faces.

a)

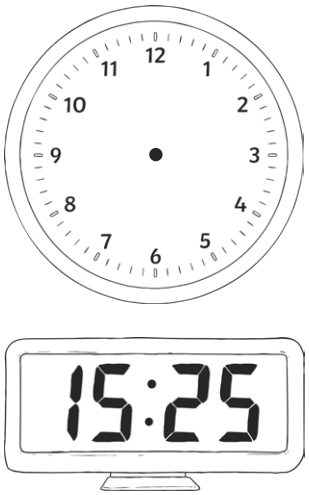

b)

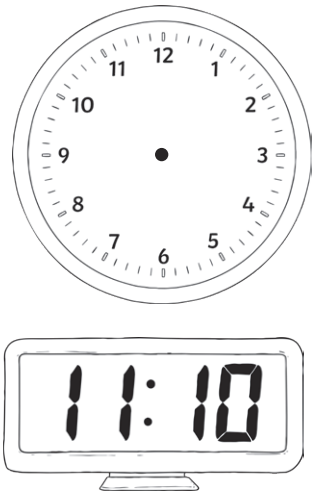

c)

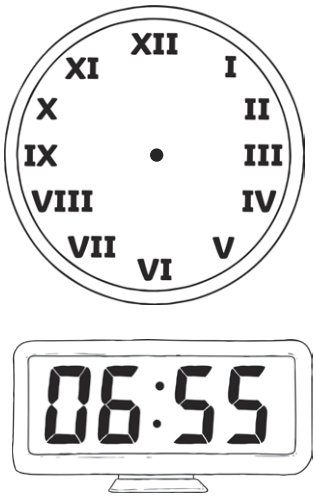

d)

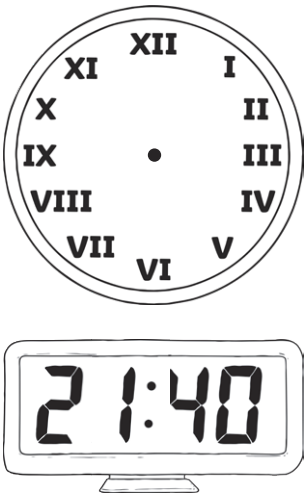

e)

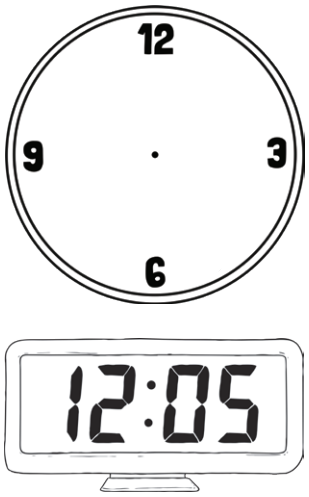

f)

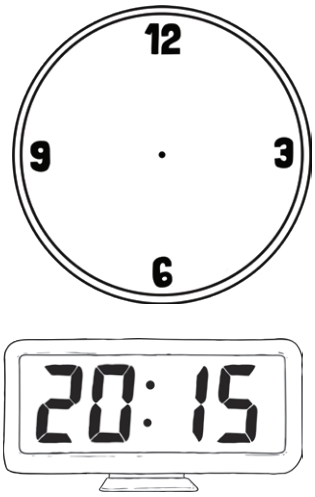

Converting Time Between Digital and Analogue Clocks **Answers**

1.

a) **05:25** also accept **17:25**

b) **07:50** also accept **19:50**

c) **01:40** also accept **13:40**

d) **08:05** also accept **20:05**

e) **04:20** also accept **16:20**

f) **11:35** also accept **23:35**

2.

a)

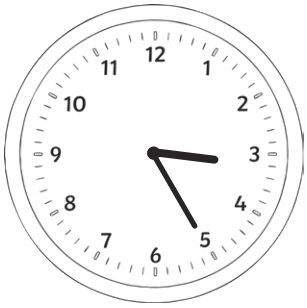

b)

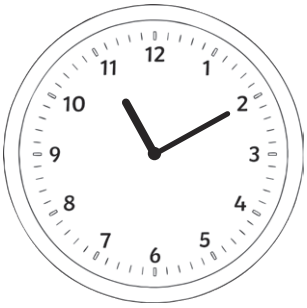

c)

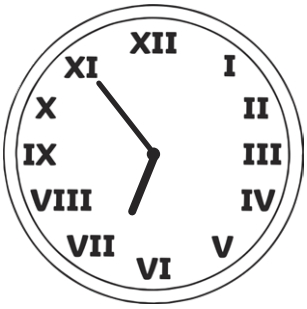

d)

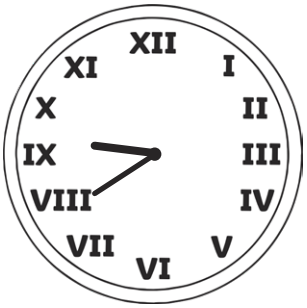

e)

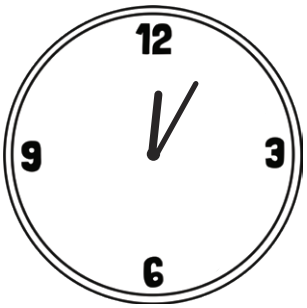

f)

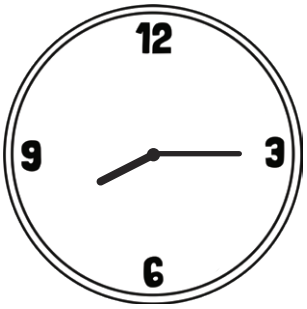

Converting Time Between Digital and Analogue Clocks

1. Convert the following times on these analogue clocks to digital time.

a)

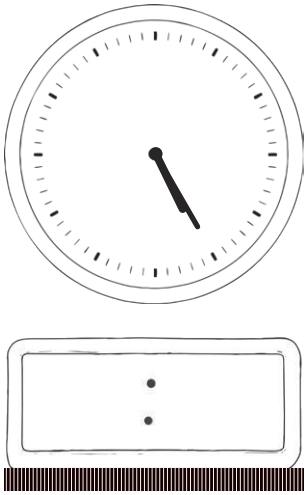

b)

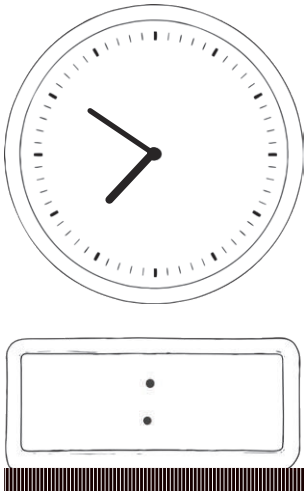

c)

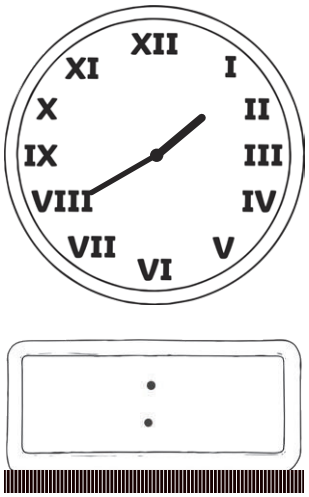

d)

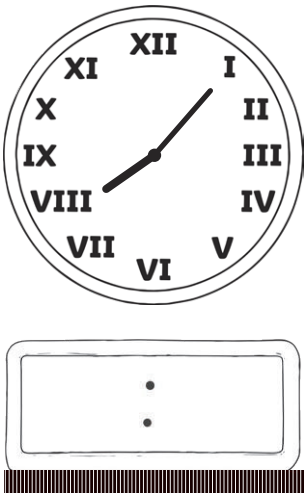

e)

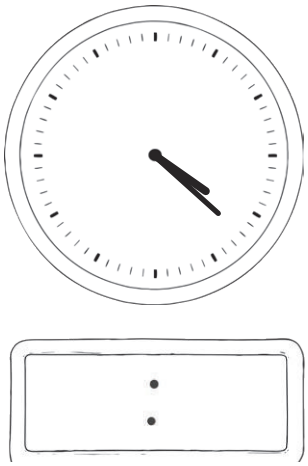

f)

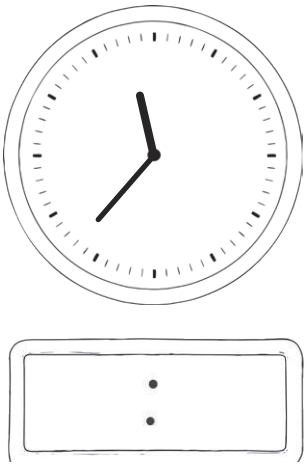

2. Draw the following times on these clock faces.

a)

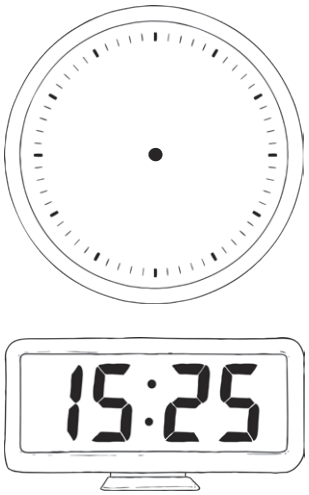

b)

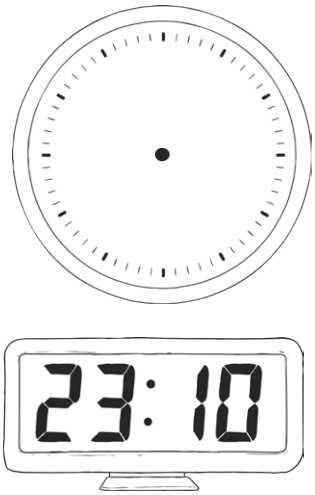

c)

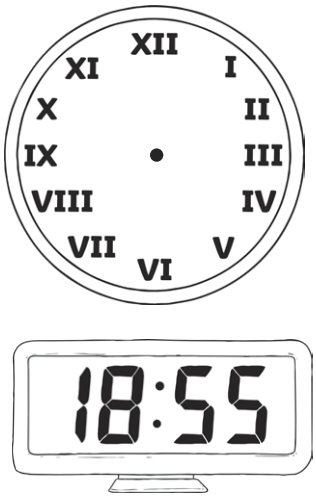

d)

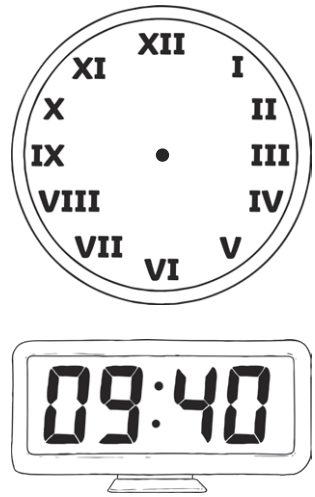

e)

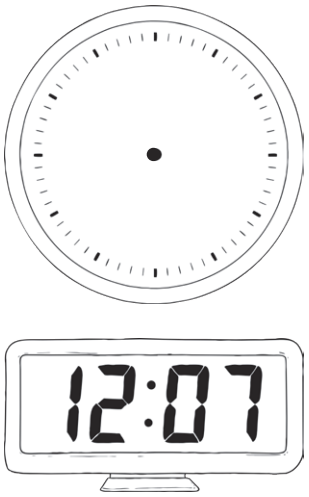

f)

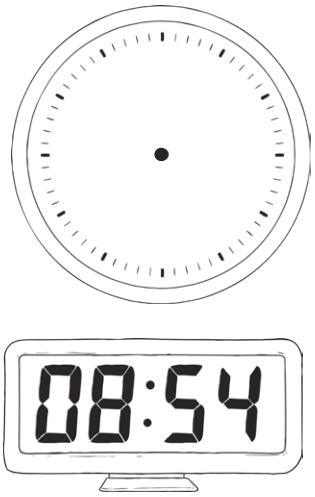

Converting Time Between Digital and Analogue Clocks **Answers**

1.

a) **05:25** also accept **17:25**

b) **07:50** also accept **19:50**

c) **01:40** also accept **13:40**

d) **08:05** also accept **20:05**

e) **04:22** also accept **16:22**

f) **11:37** also accept **23:37**

2.

a)

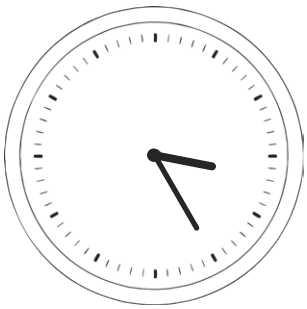

b)

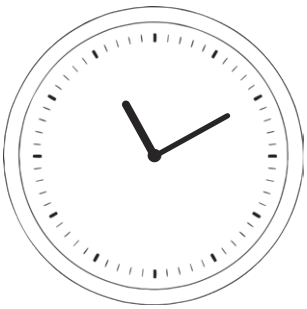

c)

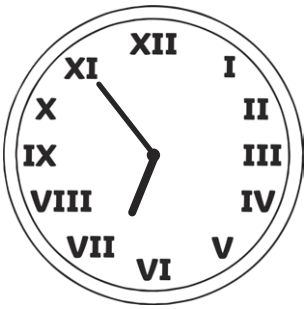

d)

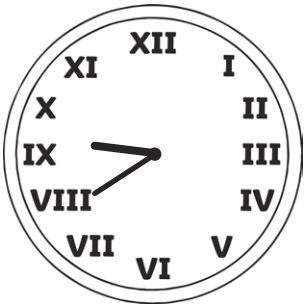

e)

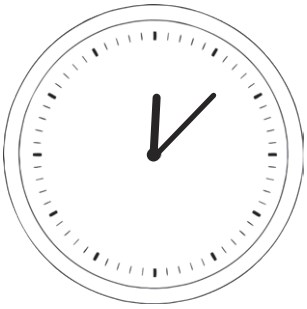

f)

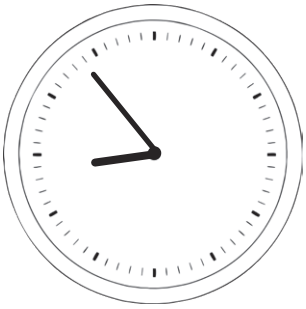